Small Connected Planar Graph with 1-Cop-Move Number 4

Wei Quan Lim
National University of Singapore

arXiv:1912.07004v1 [cs.DM] 15 Dec 2019

Abstract

This paper describes a 720-vertex connected planar graph $\mathbb{G}$ such that $cop_1(\mathbb{G})$, denoting the minimum number of cops needed to catch the robber in the 1-cop-move game on $\mathbb{G}$, is at least 4 and at most 7. Furthermore, $\mathbb{G}$ has a connected subgraph $\mathbb{H}$ such that $cop_1(\mathbb{H})$ is exactly 4, meaning that 4 cops are barely sufficient to catch the robber in the 1-cop-move game on $\mathbb{H}$. This is a significant improvement over the graph given by Gao and Yang in 2017 [8].

Acknowledgements

I would like to thank Ziyuan Gao for introducing me to this interesting problem in the first place, as well as for giving me very helpful feedback on drafts of this paper. This research was partly supported by Singapore MOE AcRF Tier 2 project MOE2018-T2-1-160.

1 Introduction

The abstract game of Cops and Robbers is a perfect-information 2-player game on a graph G with two other parameters c and k. Player C (for Cops), has c cops, and first places each of them at a vertex of G. Player R (for Robbers) then places the robber at a (different) vertex of G. After that, C and R take turns to make a move. On R's turn, R may move the robber by 1 step, namely from its current vertex along an edge to a neighbouring vertex. On C's turn, C may move up to k cops, each by 1 step. The classical variant where $k = c$ was introduced decades ago [1], whereas the variant where $k = 1$ has been the subject of mathematical study only in the past few years [10, 3, 12, 2]. In general, this game is called the **k-cop-move game** with c cops on G. If eventually some cop moves to the same vertex as the robber, then C wins, otherwise R wins. (As defined here, neither cops nor robbers are not forced to move on each turn. For some other variants see [5, 7, 10].)

A natural question is, how many cops are needed to catch the robber on a given graph? Specifically, the classical **cop number** for G, denoted by $\boldsymbol{cop}(G)$, is the minimum c such that player C (Cops) wins (i.e. has a winning strategy for) the c-cop-move game with c cops on G. And the **k-cop-move number** for G, denoted by $\boldsymbol{cop}_k(G)$, is the minimum c such that C wins the k-cop-move game with c cops on G. The class of graphs with cop number c has been characterized for $c = 1$ by Nowakowski and Winkler [9] and for general c by Clarke and MacGillivray [6]. It is also natural to ask whether the cop number is bounded for the class $\mathbb{P}$ of ***finite connected planar graphs***, since the edge connections in a planar graphs are in some sense local. Indeed, Aigner and Frommel showed that $cop(G) \leq 3$ for every graph G in $\mathbb{P}$. In contrast, much less is known about the 1-cop-move game for $\mathbb{P}$ [4]. Although Bal et al. [2] did show that $cop_1(G) \in O(\sqrt{n})$ for every graph G in $\mathbb{P}$ with n vertices, it is conjectured that there is in fact a fixed upper bound on $cop_1(G)$ for every graph G in $\mathbb{P}$, but this remains unproven.

Recently, Gao and Yang constructed a graph D with $cop_1(D) > 3$ [8], settling the question of whether there is even such a graph, which was posed as an open problem by Sullivan et al. [11]. However, they were unable to prove their conjecture that $cop_1(D) = 4$, nor were they able to find a simpler construction. D is constructed by replacing each face of a dodecahedron with a number of nested pentagonal layers, where the k-th layer from the centre has $20 \cdot (k+1)$ vertices. In their paper, they used 49 layers (in each face), resulting in more than 280000 vertices in D. It seems that, although the number of layers can be reduced without essentially affecting their solution, the resulting graph is likely to still have more than 10000 vertices.

This paper provides an improved answer to that problem, namely a much smaller graph $\mathbb{G}$ with merely 720 vertices and a proof that $4 \leq cop_1(\mathbb{G}) \leq 7$, as well as a connected subgraph $\mathbb{H}$ of $\mathbb{G}$ with $cop_1(\mathbb{H}) = 4$. It is hoped that the techniques used here, while somewhat ad-hoc, will be helpful in figuring out the answer to the (still-open) question of whether there is a graph with 1-cop-move number 5 or even larger.

2 The Construction

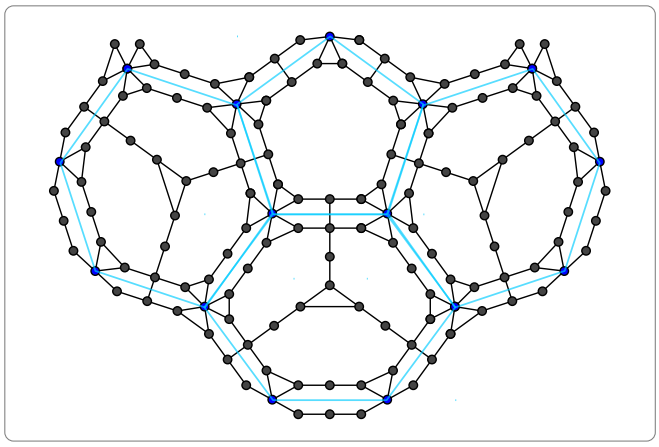

To build the desired graph $\mathbb{G}$, we first start from the truncated icosahedron B (a.k.a. the soccer ball graph) with 12 pentagonal faces and 20 hexagonal faces, and retain its vertices but replace its faces as depicted in the diagram on the right for one pentagonal face and three of its neighbouring hexagonal faces.

The blue vertices (each with degree 6 in $\mathbb{G}$) are the vertices of B, and the black vertices are added vertices. Note that $\mathbb{G}$ has the same symmetries (i.e. automorphism group) as B. There are 15 black vertices added to each pentagonal face, and 24 black vertices added to each hexagonal faces, and 60 blue vertices in total, and so $\mathbb{G}$ has $15 \cdot 12 + 24 \cdot 20 + 60 = 720$ vertices in all.

3 The Robber Evades 3 Cops

We shall now establish that $cop_1(\mathbb{G}) > 3$, by explaining the winning strategy for player R (Robber). The general idea is for the robber to stick to the **key vertices**, defined as the vertices of B (blue in the diagram), and move safely to another key vertex whenever a cop gets too close, where **moving safely** to a vertex t means to move to t in such a way that the cops cannot catch the robber along the way and no cop is next to t when the robber reaches t. We shall use the following easy lemma throughout the analysis.

Lemma 1 (Nearness Lemma). On the robber's turn, if the robber is nearer to a key vertex t than any cop, then the robber can move safely to t by following any shortest path to t without stopping.

Proof. Take any shortest path P from the robber's starting vertex v to t. For each vertex w on P, just after the robber reaches w, no cop can reach w immediately after that, since its starting vertex u is further from t than v and so $d_{\mathbb{G}}(u,w) \geq d_{\mathbb{G}}(u,t) - d_{\mathbb{G}}(w,t) > d_{\mathbb{G}}(v,t) - d_{\mathbb{G}}(w,t) = d_P(v,w)$. ◇

Specifically, after the cops are placed, R places the robber at a key vertex that has no cop at or next to it (which is always possible since each cop can be at or next to at most one key vertex), and then over subsequent turns R repeats the following indefinitely:

1. **Stay phase**: Stay at the key vertex v (i.e. do not move the robber) until a cop moves to a vertex w adjacent to v. By symmetry, there are essentially 3 possible positions for w relative to v as depicted in Figure 1, and no cop is at any other neighbour of v.
2.

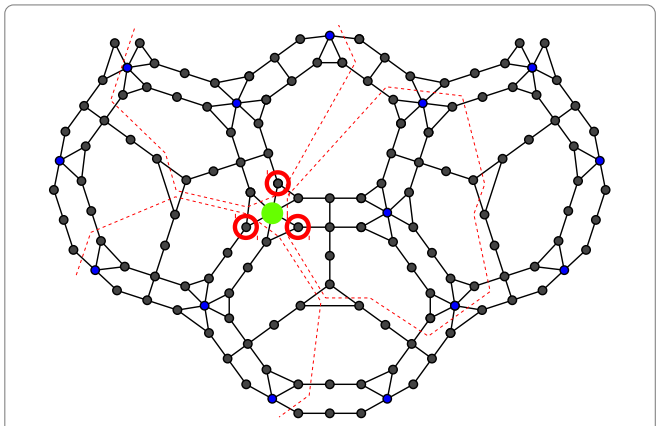

Travel phase: Let A_1, A_2, A_3 be the red-dotted regions in Figure 1 on the lower-left, upper-left, and right respectively. Each A_i encloses vertices within 4 steps from some key vertex v_i that is 4 steps away from v, except v and some neighbours of v. There are two possible situations:
   - ✧ There is exactly one cop in each of A_1, A_2, A_3.
   - ✧ There is no cop in some of A_1, A_2, A_3.

   In either situation, it is possible to move safely to some key vertex, as we shall show subsequently.

Figure 1: At the start of the travel phase, the robber (solid green circle) is at a key vertex v and there is a cop at exactly one neighbour w of v, and there are 3 possible positions of w (red-circled vertices).

3.1 One cop in each region

We first deal with the situation where there is exactly one cop in each of A_1, A_2, A_3. As noted earlier, there are essentially 3 cases for w (and no cop is at any other neighbour of v):

1. w is in A_2 and 1 step away from A_3.
2. w is in A_1 and 1 step away from A_2.
3. w is in A_3 and 1 step away from A_1.

3.1.1 Case 1

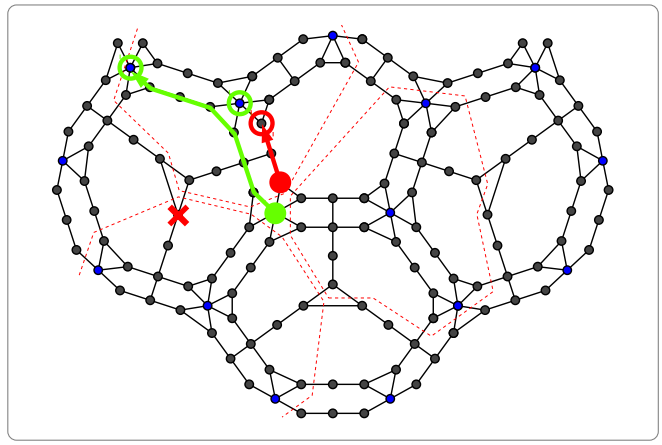

If the cop in A_1 is not at the X-marked vertex x_1 in the diagram on the right, then the robber can use the green path to move safely to one of the green-circled key vertices t, v_2 (t is the one on the left) or back to v.

More precisely, after the robber takes the first step along the green path, if the cop at w immediately starts moving along the red path, then the robber can move back to v. Otherwise, the robber can continue along the green path, and by the Nearness Lemma the cop that was at w must follow along the red path to guard v_2 (i.e. prevent the robber from moving safely to v_2), after which the robber would be 4 steps away from t and the cops would all still be at least 5 steps away from t, since every cop in A_1 and A_3 was initially at least 6 steps away from t, so by the Nearness Lemma the robber can move safely to t.

. . . . . .

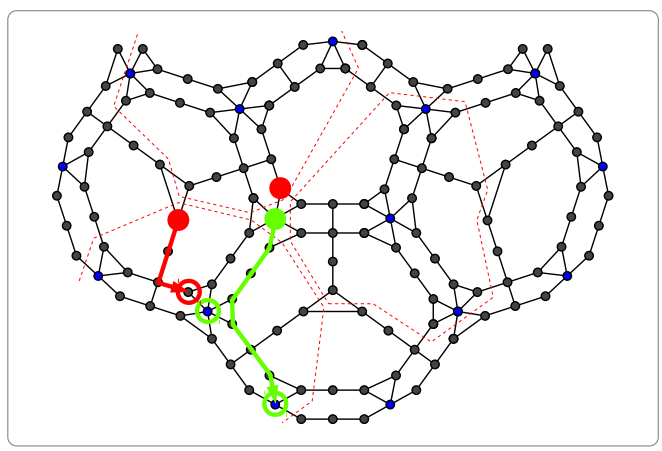

But if the cop in A_1 is at x_1, then the robber can instead use the green path as shown on the right to move safely to one of the green-circled key vertices u, v_1 (u is the one on the bottom).

More precisely, when the robber takes the first 3 steps along the green path, the cop that was at x_1 must follow along the red path to guard v_1 by the Nearness Lemma, after which the robber would be 4 steps away from u and the cops would all still be at least 5 steps away from u, so by the Nearness Lemma the robber can move safely to u.

3.1.2 Case 2

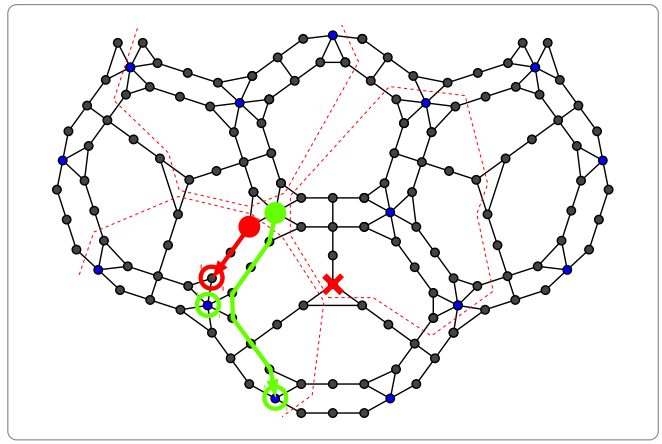

If the cop in A_3 is not at the X-marked vertex x_3 in the diagram on the right, then (exactly like in case 1a) the robber can use the green path to move safely to one of the green-circled key vertices u, v_1 (u is the one on the bottom) or back to v.

More precisely, after the robber takes the first step along the green path, if the cop at w immediately starts moving along the red path, then the robber can move back to v. Otherwise, the robber can continue along the green path, and by the Nearness Lemma the cop that was at w must follow along the red path to guard v_1, after which the robber would be 4 steps away from u and the cops would all still be at least 5 steps away from u, since every cop in A_2 and A_3 was initially at least 6 steps away from t, so by the Nearness Lemma the robber can move safely to u.

. . . . . .

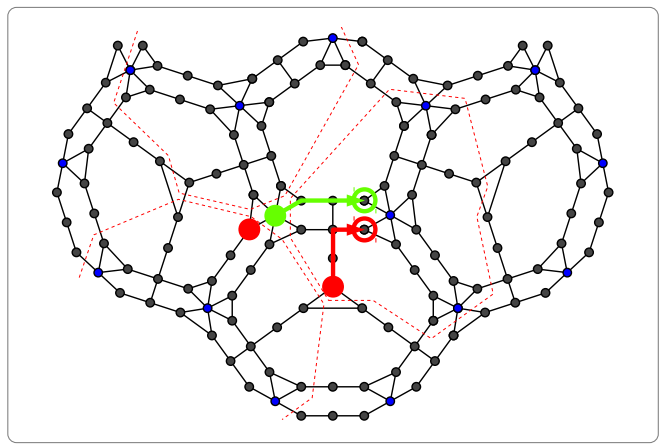

But if the cop in A_3 is at x_3, then the robber can instead use the green path as shown on the right to move safely to the green-circled vertex m, after which ***either*** the robber can move safely to v_3, ***or*** the cop that was initially at x_3 must next move to the red-circled vertex, and the other cops are still in $A_1 \cup A_2$ (and go to Case 4).

More precisely, when the robber moves along the green path, by the Nearness Lemma the cop that was at x_3 must follow along the red path in order to guard v_3, during which no other cop can move.

3.1.3 Case 3

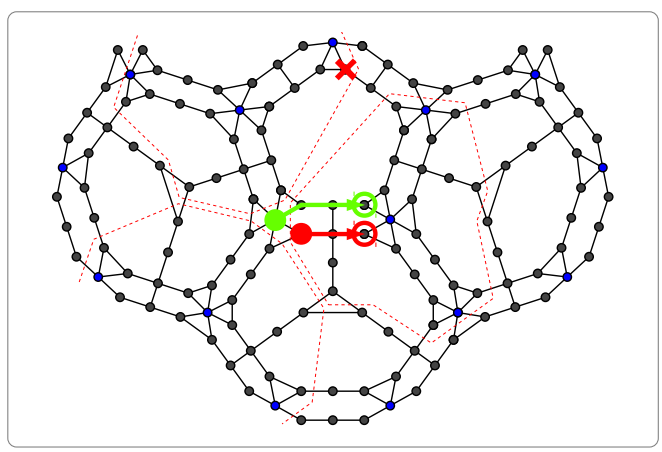

If the cop in A_2 is not at the X-marked vertex x_2 in the diagram on the right, then the robber can use the green path to move safely to the green-circled vertex m or back to v. And in the former case, ***either*** the robber can move safely to v_3, ***or*** the cop that was initially at x_2 must next move to the red-circled vertex, and the other cops are at most 1 step outside $A_1 \cup A_2 \setminus \{x_2\}$ (and go to Case 4).

More precisely, after the robber takes the first step along the green path, if the cop at w immediately starts moving along the red path, then the robber can move back to v. Otherwise, the robber can continue along the green path, and by the Nearness Lemma the cop that was at w must follow along the red path in order to guard v_3, during which no other cop can move.

. . . . . .

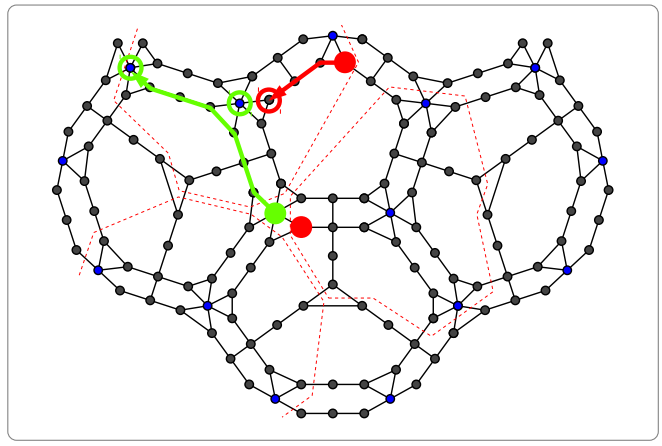

But if the cop in A_2 is at x_2, then (essentially like in case 1b) the robber can instead use the green path as shown on the right to move safely to one of the green-circled key vertices t, v_2 (t is the one on the left).

More precisely, when the robber takes the first 3 steps along the green path, the cop that was at x_2 must follow along the red path to guard v_2 by the Nearness Lemma, after which the robber would be 4 steps away from t and the cops would all still be at least 5 steps away from t, so by the Nearness Lemma the robber can move safely to t.

3.1.4 Case 4

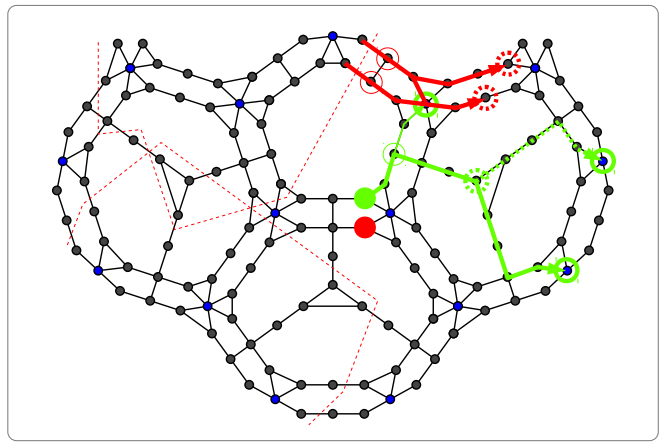

The two unfinished cases above (i.e. 2b and 3a) can be handled in the same way. The robber is now at vertex m as shown on the right (solid green circle) and is next to move. One cop is at a nearby vertex n (solid red circle), and the other two cops are each at a vertex in one of the two red-dotted regions. From here, the robber can move safely to one of the green-circled key vertices v_4, v_5, v_6 (named in clockwise order around the 'hexagon' from the top-left).

To establish this, first observe that the robber can move safely along the green path to the thin-green-circled vertex. After that, the cop that was in A_2 must within the next move get to within 2 steps from v_4 (i.e. reach or pass a thin-red-circled vertex) in order to guard it by the Nearness Lemma.

So if the robber cannot reach v_4 safely, the cop that was at n can move at most 1 step so far, and hence the robber can continue moving safely along the green path to the dotted-green-circled vertex. At this point, the robber is only 5 steps away from v_5, so the cop from A_2 must within the next move get to within 5 steps from v_5 (i.e. reach a dotted-red-circled vertex) in order to guard it by the Nearness Lemma, and hence must have taken at least 5 steps. But if the cop from A_2 does move in this manner, then no other cop can have moved so far, and hence the robber can safely move along the rest of the green path to v_6 by the Nearness Lemma.

3.2 No cop in some region

We finally deal with the situation where there is no cop in A_i for some $i \in \{1,2,3\}$. By symmetry, and since the cop at w must be within 4 steps from v_i in order to guard v_i by the Nearness Lemma, we only need to consider 3 cases:

1. A_3 has no cop, and w is in A_2 and just outside A_3.
2. A_3 has no cop, and w is in A_1 and just outside A_3.
3. A_1 has no cop, and w is in A_2 and just outside A_1.

3.2.1 Case 0

Before analyzing those 3 cases, we shall show how to handle a common subcase. Here we assume case 1, but it is essentially the same in the other cases.

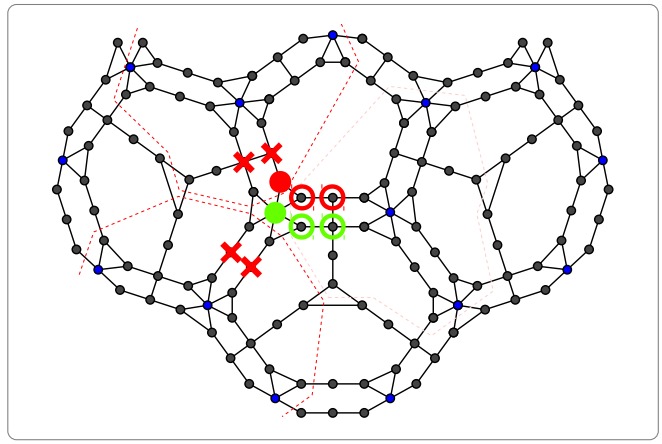

If no cop is exactly 2 steps from v, then the robber can oscillate between the green-circled vertices (see right) after moving to the nearest one, as long as the cop that was at w also oscillates between the red-circled vertices. If the cops deviate from this, the robber can thereafter move safely to either v or v_3 by the Nearness Lemma.

Henceforth in all the 3 subsequent cases we can assume that some cop is exactly 2 steps from v.

3.2.2 Case 1

By the Nearness Lemma there must be a cop in A_1, since the cop at w cannot guard v_1. Moreover, there must be a cop in the yellow-dotted region A_4 (see right), which encloses vertices outside A_3 that are within 4 steps from the key vertex v_7 at the end of the green path, otherwise the robber can use the green path to move safely to either v_3 or v_7 by the Nearness Lemma, since when the robber takes the first 3 steps along the green path, the cop that was at w must follow along the red path to guard v_3, after which the robber is only 4 steps away from v_7.

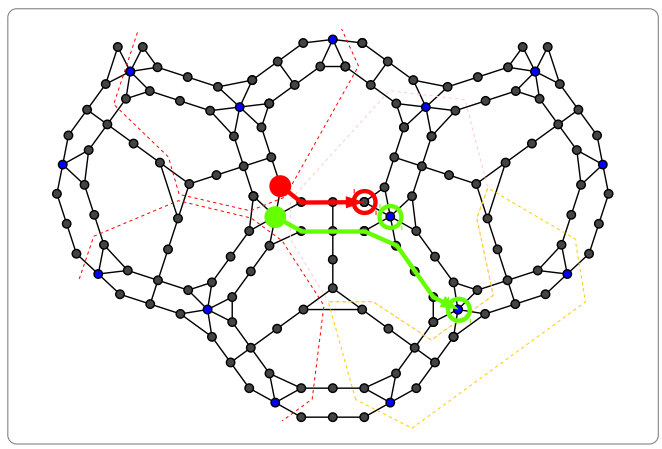

Henceforth for the rest of this case we can assume that there is exactly one cop in each of A_1, A_2, A_4.

. . . . . .

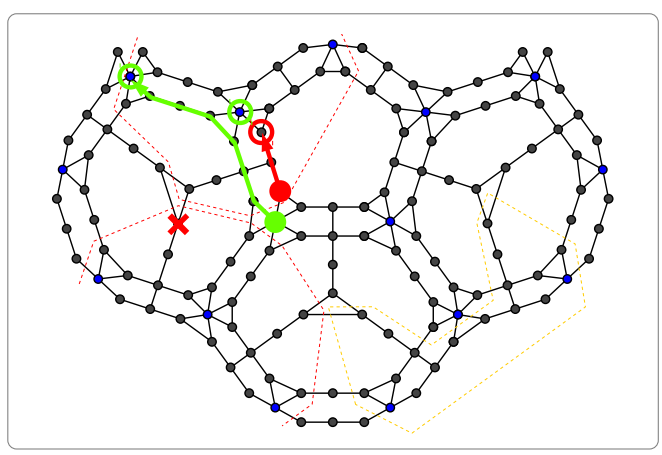

Since the cop in A_1 is exactly 2 steps from v, and in particular not at the X-marked vertex x_1 (see right), the robber can use the green path to move safely to one of the key vertices t, v_2 or back to v, exactly like in Section 3.1.1 (though the third cop is in A_4 rather than A_3).

3.2.3 Case 2

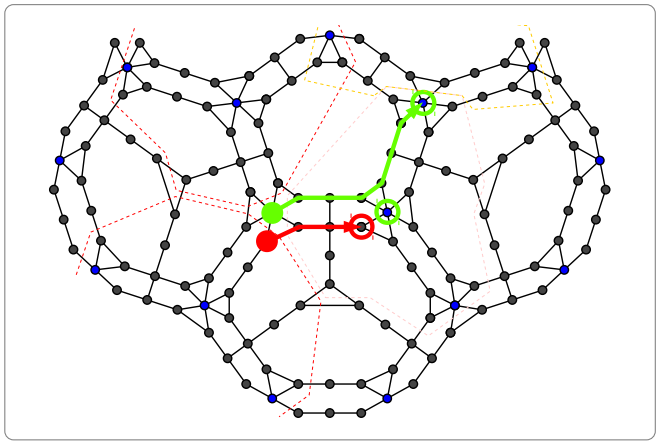

By the Nearness Lemma there must be a cop in A_2, since the cop at w cannot guard v_2. Moreover, there must be a cop in the yellow-dotted region A_5 (see right), which encloses vertices outside A_3 that are within 4 steps from the key vertex v_4 at the end of the green path, otherwise the robber can use the green path to move safely to either v_3 or v_4 by the Nearness Lemma, since when the robber takes the first 3 steps along the green path, the cop that was at w must follow along the red path to guard v_3, after which the robber is only 4 steps away from v_4.

Henceforth for the rest of this case we can assume that there is a cop in each of A_1, A_2, A_5.

. . . . . .

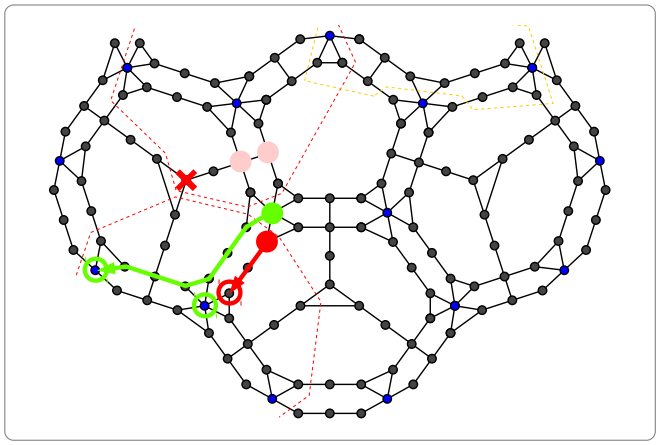

If the cop exactly 2 steps from v is in A_2, then there is exactly one cop in each of A_1, A_2, A_5, and in particular there is no cop at the X-marked vertex (see right), and so the robber can use the green path to move safely to one of the green-circled key vertices u', v_1 (u' is the one on the left) or back to v, exactly like in Section 3.1.2 (though the third cop is in A_5 rather than A_3).

. . . . . .

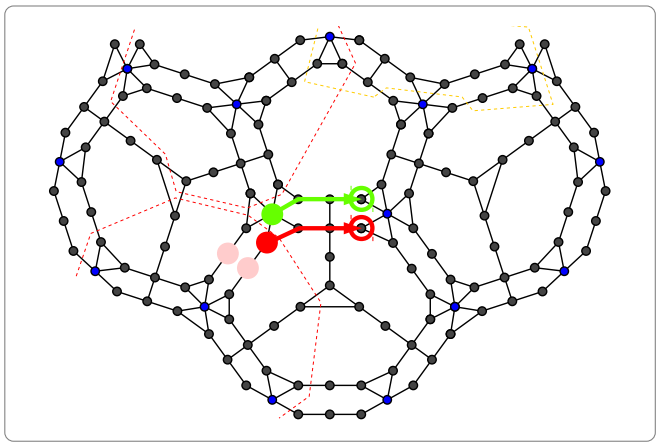

But if the cop exactly 2 steps from v is in A_1, then there are already 2 cops in A_1, and so the third cop must be in $A_2 \cap A_5$. Thus the robber can use the green path (see right) to move safely to the green-circled vertex m, and the cop at w must follow along the red path to the red-circled vertex n in order to guard v_3 by the Nearness Lemma, during which the other cops cannot move and hence remain within $A_1 \cup A_2$.

Thus after moving along the green path to m, if the robber cannot reach v_3 safely in the next move, then on that move it must be that one cop is at n and the other two cops are in $A_1 \cup A_2$, and this situation is covered by Section 3.1.4.

3.2.4 Case 3

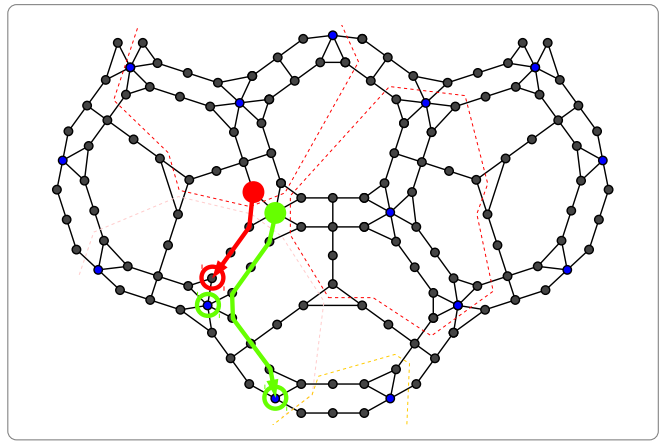

By the Nearness Lemma there must be a cop in A_3, since the cop at w cannot guard v_3. Moreover, there must be a cop in the yellow-dotted region A_6 (partly shown on the right) that encloses vertices outside A_1 that are within 4 steps from the key vertex u at the end of the green path, otherwise the robber can use the green path to move safely to either v_1 or u by the Nearness Lemma, since when the robber takes the first 3 steps along the green path, the cop that was at w must follow along the red path to guard v_1, after which the robber is only 4 steps away from u.

Since A_2, A_3, A_6 are disjoint, we can for the rest of this case assume that there is exactly one cop in each of A_2, A_3, A_6.

. . . . . .

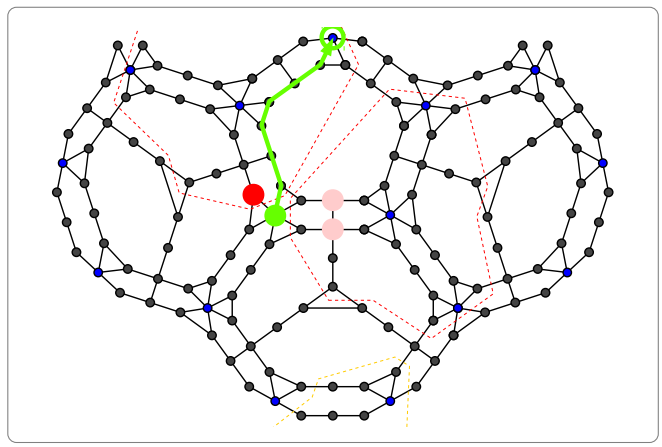

Since the cop in A_3 is exactly 2 steps from v, and in particular is at least 8 steps away from the green-circled key vertex t' (see right), the robber can use the green path to move safely to either t' or back to v.

More precisely, after the robber takes 1 step along the green path, if the cop that was at w moves away from v then the robber can move safely back to v, otherwise the robber can continue moving safely along the green path since it is already only 6 steps away from t'.

4 7 Cops Catch the Robber

Even though it seems like the robber can barely manage to escape from 3 cops using the strategy given in the previous section, it is partly because in that strategy the robber waits until a cop is right next to it, and there does not seem to be a concise strategy for 4 cops to catch the robber, if there is one at all.

Nevertheless, it is not too hard to give a winning strategy for 7 cops, establishing that $cop_1(\mathbb{G}) \leq 7$, which we shall do in this section. The intuitive idea behind this strategy is to use some cops to 'guard' some vertices so as to restrict the robber to certain possible regions. At the start we move the cops into an initial 'guarding' configuration, and thereafter in each phase we keep the robber 'confined' to a region using some cops while moving the other cops to new 'guarding' positions to 'divide' that region, so that the robber would now be 'confined' to a smaller region.

4.1 Hexagon Guarding

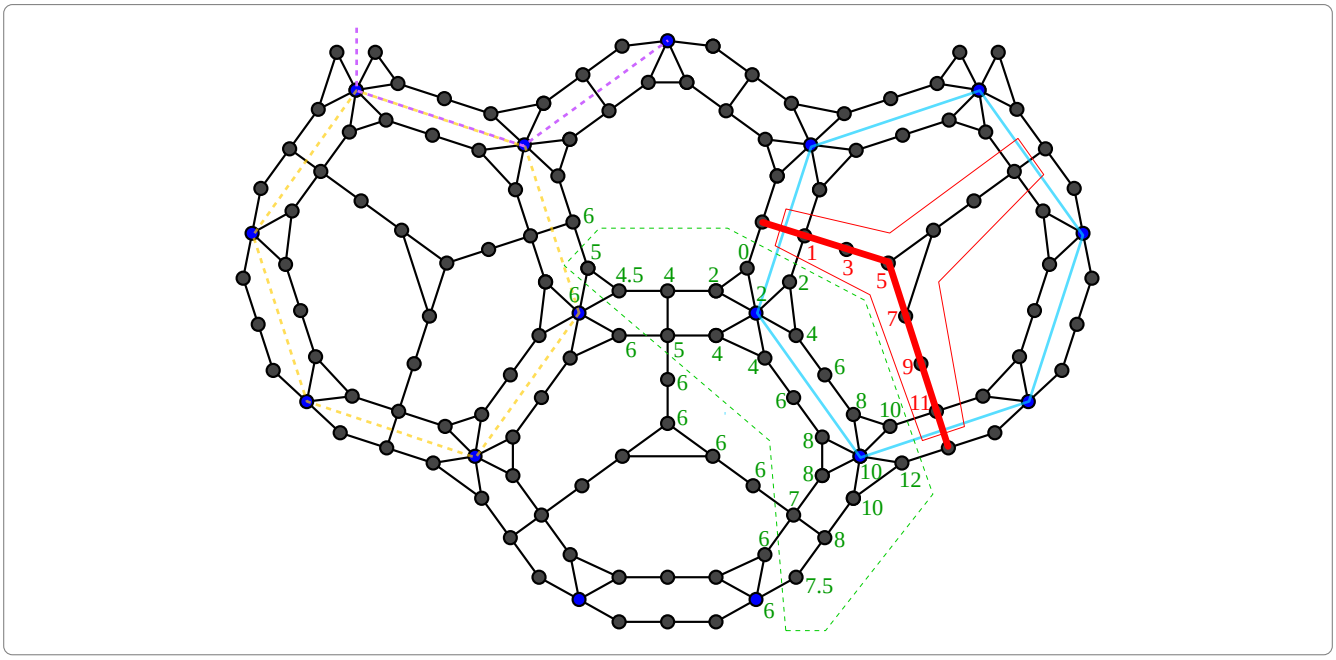

We begin with a lemma concerning how one cop can be used to guard a hexagon (shown below in blue), namely to guard the three 'sides' of a hexagonal face of the truncated icosahedron B that are adjacent to the neighbouring pentagonal faces, in the sense of preventing the robber from 'crossing over'. The rough idea is that the cop will try to stay in the **central vertices** of the hexagon, namely at one of the three vertices of the triangle in the centre of the hexagon, and move towards one 'side' only when the robber gets close to that side.

For a cop to guard the blue hexagon, it must stay within the red-outlined region, and its position must be as follows.

If the robber is within a **proximal region** of the hexagon, shown as the green-dotted region (the other two proximal regions are positioned symmetrically around the hexagon), it is labelled according to the number on its vertex as shown, and the cop must be ***either*** on the shown red path and labelled according to the number on its vertex, ***or*** at the central vertex beside the red path (next to both the 5-labelled and 7-labelled vertices) and labelled 5 or 7, whichever is furthest from the robber's label. Define the **deviation** of such a cop to be the (absolute) difference between the cop's label and the robber's label. (The labelling is different for a cop guarding another hexagon.) If the robber is not within any proximal region or its corresponding red path, it is labelled 6, and the cop's **deviation** is defined to be $2d+1$ where d is its distance from the nearest central vertex. If the robber is on the red path, the cop's **deviation** is defined to be $2d+1$ where d is its distance from the robber. Intuitively, the cop's deviation captures roughly how far it is from being able to guard its hexagon, where any deviation of 1 or less is optimal.

We say that the cop **guards** this hexagon iff the cop is positioned as stated above and its deviation is at most 2. Clearly, if such a cop can move on every turn, then it can preserve this invariant and hence prevent the robber from crossing the red path (i.e. moving to any of its vertices) without getting caught. In general, we want to maintain this even with multiple cops each guarding some hexagon. To do so, we say that a set S of cops **strongly guard** their hexagons iff the cops in S guard distinct non-adjacent hexagons and furthermore at most one cop in S has deviation more than 1, and we shall prove the following crucial lemma.

Lemma 2 (Hexagon Guard Lemma). Take any game state where it is the robber's turn and some set S of cops strongly guard their hexagons. Then from that point onwards, the cops can either win or indefinitely preserve the invariant that the cops in S strongly guard their hexagons after the cops' turn. If additionally no three cops in S guard hexagons that are all adjacent to the same hexagon, then in the latter case the cops can move in such a way that infinitely often on their turn no cop in S moves.

Proof. We can assume that the robber does not move next to a cop, otherwise the cops can immediately win. Thus the robber cannot move onto the red path for any cop in S. Observe that when the robber moves, the deviation of each cop in S is still well-defined, and there are at most two relevant cops in S, where a cop in S is **relevant** iff the robber moved within, into or out of a proximal region of the hexagon guarded by that cop. So when the robber moves, only relevant cops in S can have their deviations changed, and by at most 2, whereas irrelevant cops in S have their deviation remaining at 1. Also, if the new deviation for a relevant cop in S is more than 1, then either the robber is now in a proximal region for that cop, in which case it is possible for the cop to move (in one step) to a vertex on the red path to adjust its deviation from d to $|d-2|$, or the robber has just left a proximal region, in which case it is possible for the cop to move to a central vertex to adjust its deviation in the same way. There are two main cases:

1. There is at most one cop in S whose deviation d changed. If now $d \leq 2$, then the invariant still holds. But if now $d > 2$, then that cop can move to adjust its deviation to $|d-2|$, hence preserving the invariant since $2 < d \leq 4$ implies $|d-2| \leq 2$.
2. There are exactly two relevant cops in S with deviations d, d' where initially $d \geq d'$, and their deviations changed by at most 1 each. By the strong guarding invariant, initially $d \leq 2$ and $d' \leq 1$, so now $d \leq 3$ and $d' \leq 2$. If now $d \leq 1$, the invariant already holds. But if now $d > 1$, then the cop with deviation d can move to adjust its deviation to $|d-2|$, hence preserving the invariant since $1 < d \leq 3$ implies $|d-2| \leq 1$.

We now list the remaining cases for two relevant cops in the following tables. By symmetry we can assume that one of the relevant cops in S guards the blue hexagon, and the robber is in the upper half of the green-dotted region. The first table is for when the other relevant cop in S guards the purple-dotted hexagon (partly shown), and the second and third tables are for when the other relevant cop in S guards the yellow-dotted hexagon. Each case is given on a separate row, characterized mainly by the change in the labels for the robber given in the first column (with respect to those two cops). For each pair of robber label changes, there are only a few cases in which we need to move a cop to preserve the invariant, and in each case we can indeed move just one of those two cops to do so, resulting in the cop label changes given in the second column.

Robber labels	**Cop labels**
$(6,6) \to (5,4.5)$	$(5,7) \to (5,5)$
$(6,6) \to (5,4.5)$	$(7,7) \to (7,5)$
$(5,4.5) \to (6,6)$	$(5,3) \to (5,5)$
$(5,4.5) \to (6,6)$	$(3,5) \to (5,5)$

Robber labels	**Cop labels**
$(6,2) \to (5,0)$	$(5,3) \to (5,1)$
$(6,2) \to (5,0)$	$(7,3) \to (7,1)$
$(5,0) \to (6,2)$	$(3,1) \to (5,1)$
$(6,2) \to (4.5,2)$	$(7,1) \to (5,1)$
$(6,2) \to (4.5,2)$	$(7,3) \to (5,3)$
$(4.5,2) \to (6,2)$	$(3,1) \to (5,1)$
$(4.5,2) \to (6,2)$	$(3,3) \to (5,3)$

Robber labels	**Cop labels**
$(4.5,2) \to (5,0)$	$(5,3) \to (5,1)$
$(4.5,2) \to (5,0)$	$(3,3) \to (3,1)$
$(5,0) \to (4.5,2)$	$(7,1) \to (5,1)$
$(4.5,2) \to (4,4)$	$(5,1) \to (5,3)$
$(4.5,2) \to (4,4)$	$(3,1) \to (3,3)$
$(4,4) \to (4.5,2)$	$(5,5) \to (5,3)$
$(4,4) \to (4.5,2)$	$(3,5) \to (3,3)$

Finally, under the additional assumption that no three cops in S guard hexagons that are all adjacent to the same hexagon, we shall prove that player C (Cops) can move the cops in S as stipulated above to preserve the invariant, such that after finitely many turns the game will reach a state where it is C's turn and C does not need to move any cop in S to preserve the invariant (i.e. the invariant is already satisfied). To do so, we shall consider any robber strategy where C always has to move some cop in S to preserve the invariant, and show that it is impossible.

Each robber move must change the cop deviations, so we can assume that one of the relevant cops x in S guards the blue hexagon, and it is not hard to verify that:

1. The robber cannot move to an adjacent vertex with the same robber labels (including moving to or from a central vertex or along one of the broken edges in the below-left diagram).
2. The robber cannot move to a vertex with the same robber labels as one move ago (including moving backwards along the same edge that it used in the previous turn), otherwise the invariant would still be satisfied without any cop moving. This entails checking each of the above cases one by one:
   (a) First main case: Only one cop in S has deviation changed after the (previous) robber move. With respect to that cop, let c, r be the labels for the cop and robber respectively after that move, and r' be the robber label before that move. It must be that $|c-r| > 2$ to make that cop move, hence by symmetry we can assume $c+2 < r$, and the new cop label is $c+2$. Trivially $r \le r'+2$ (see the diagram in Section 4.1), yielding $c < r'$. And $r' \le c+2$ since that cop was guarding its hexagon before the robber move. Thus $c < r' \le c+2$ and hence $|(c+2)-r'| \le 2$, so if the robber returns to the previous labels, then no cop needs to move.
   (b) Second main case: Exactly two cops in S have deviations d, d' changed after the (previous) robber move, each by at most 1, where initially $d \ge d'$ and so $d' \le 1$. It must be that after that move $d > 1$ to make the corresponding cop move. With respect to that cop, let c, r be the labels for the cop and robber respectively after that robber move. Then $|c-r| > 1$, so by symmetry we can assume $c+1 < r$, and the new cop label is $c+2$. It cannot be that $r' < c$, otherwise $r \le r'+2 \le c+1.5 \le r$, which forces $r = r'+2 = c+1.5$ and implies that r, r' are distinct non-integers, which is impossible (see the diagram in Section 4.1). Thus $c \le r' \le c+2$ and hence $|(c+2)-r'| \le 2$, so the robber must not return to the previous labels, otherwise we once again have $d \le 2$ and $d' \le 1$ and hence no cop needs to move.
   (c) Remaining cases: We can easily check that, in each row of the above tables, the new cop labels satisfy the desired invariant with the old robber labels.

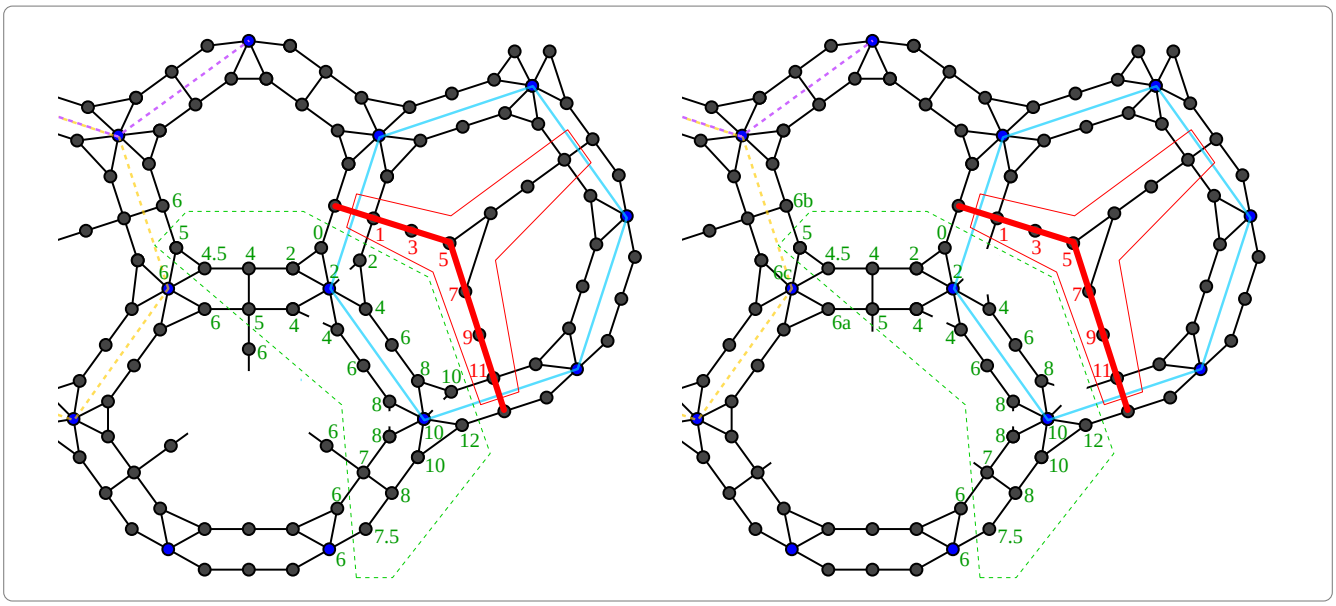

From these we can infer that the robber also cannot move to the vertices erased in the below-right diagram. For convenience, we also mark three of the 6-labels as $6a, 6b, 6c$ to distinguish those vertices for easy reference later.

It remains to analyze all ways the robber can enter the proximal region for x (classified by the robber label sequence):

1. The robber moves $6a \to 5$. For the invariant to be violated after that, there must be a cop y in S guarding the yellow hexagon, and the robber label for y changes $4 \to 5$, and the cop labels for (x,y) must be initially $(7,3)$. But the cops can move $(7,3) \to (5,3)$, after which the robber cannot move $(5,5) \to (4,4)$ (vertically) otherwise the cops do not need to move. So the robber must continue $(5,5) \to (4,6)$ (horizontally), and the cops continue $(5,3) \to (5,5)$. After that, the robber is forced to continue $(4,6) \to (2,6) \to (0,5) \to (2,4.5)$, and the cops continue $(5,5) \to (3,5) \to (1,5)$ and then do not need to move (on the next turn).
2. The robber moves $6b \to 5$. For the invariant to be violated after that, there must be a cop y in S guarding the purple hexagon, and the robber label for y changes $4 \to 4.5$, and the cop labels for (x,y) must be initially $(7,3)$. But the cops can move $(7,3) \to (5,3)$, after which the robber cannot move $(5,4.5) \to (4.5,5)$, and so must continue $(5,4.5) \to (6,6) \to (4.5,5)$, and the cops continue $(5,3) \to (5,5)$, and then do not need to move.
3. The robber moves $6c \to 5$. Then for the invariant to be violated after that move, there must be a cop y in S guarding either the purple hexagon or the yellow hexagon.
   (a) If y is guarding the purple hexagon, then the robber label for y changes $6 \to 4.5$, and the cop labels for (x,y) must be initially $(5,7)$ or $(7,7)$. y moves $7 \to 5$, after which the robber cannot move $(5,4.5) \to (6,4)$, and so must continue $(5,4.5) \to (4.5,5)$. It must be that the cop labels are now $(7,5)$ to force them to continue $(7,5) \to (5,5)$. But after that the robber must continue $(4.5,5) \to (4,6)$ or $(4.5,5) \to (6,6)$, and then the cops do not need to move.
   (b) If y is guarding the yellow hexagon, then the robber label for y changes $2 \to 0$, and the robber must move $(6,2) \to (5,0) \to (4.5,2)$, and the cop labels for (x,y) must be initially $(5,3)$ or $(7,3)$. y moves $3 \to 1$, after which the cop labels must be $(7,1)$ to force them to continue $(7,1) \to (5,1)$. After that, the robber cannot move $(4.5,2) \to (6,2)$, and so must continue $(4.5,2) \to (4,4)$, and the cops continue $(5,1) \to (5,3)$. Again, the robber cannot move $(4,4) \to (5,5)$, but must continue $(4,4) \to (2,4.5) \to (0,5) \to (2,6)$, and the cops continue $(5,3) \to (3,3) \to (1,3) \to (1,5)$. Again, the robber cannot move $(2,6) \to (2,4.5)$, nor $(2,6) \to (4,6) \to (5,5)$ otherwise the cops continue $(1,5) \to (3,5)$ and then do not need to move. Hence the robber must continue on the path $2 \to 4 \to 6 \to 8 \to 10$ (labels for x). On the next move after that, if the robber does not enter a new proximal region, it must move $10 \to 12$ to force x to move $9 \to 11$, but on the subsequent turn no cop needs to move. Therefore there must be another cop in S guarding the hexagon just below the bottommost hexagon in the diagram, and the robber must enter its proximal region.
4. The robber moves $6c \to 4.5$. There must be a cop y in S guarding either the purple hexagon or the yellow hexagon, otherwise the cop label for x must be initially 7, and x moves $7 \to 5$, after which the robber must continue $4.5 \to 4$ or $4.5 \to 5$ so no cop needs to move.
   (a) If y is guarding the purple hexagon, then by symmetry the situation is exactly as in case 3a.
   (b) If y is guarding the yellow hexagon, then the robber label for y remains at 2, so the cop label for x must be initially 7 and x moves $7 \to 5$. At this point, the cop labels for (x,y) cannot be $(5,3)$, otherwise the robber cannot move $(4.5,2) \to (4,4)$ or $(4.5,2) \to (6,2)$, and so must continue $(4.5,2) \to (5,0) \to (6,2)$, but the cops continue $(5,3) \to (5,1)$ and then do not need to move. Therefore the cop labels must be $(5,1)$, so the robber cannot move $(4.5,2) \to (5,0)$ or $(4.5,2) \to (6,2)$, and must continue $(4.5,2) \to (4,4)$, and the cops continue $(5,1) \to (5,3)$. After that, as in the later half of case 3b, the robber must continue on the path $4 \to 2 \to 0 \to 2 \to 4 \to 6 \to 8 \to 10$ of robber labels for x, and then enter a proximal region of a hexagon that is guarded by a cop in S and just below the bottommost hexagon in the diagram.

Therefore the robber must indefinitely repeat case 3b or case 4b. But this is impossible, because it requires three cops in S guarding hexagons that are all adjacent to the same hexagon (the bottommost one in the diagram). $\diamond$

Remark. Incidentally, if three cops in S guard hexagons that are all adjacent to the same hexagon, then even if the robber is 'confined' inside the region around the central hexagon, the robber can indefinitely repeat the path $5 \to 4.5 \to 4 \to 2 \to 0 \to 2 \to 4 \to 6 \to 8 \to 10 \to 12$ to force those three cops to keep moving, which implies that the cops cannot catch the robber unless they break out of this guarding pattern! This is one reason it seems difficult to ascertain whether or not $cop_1(\mathbb{G}) = 4$.

The next lemma captures how we can **expand** strong guarding of some hexagons to an extra hexagon (using an extra cop), while still strongly guarding the original hexagons. Consequently, once the cops have confined the robber to a region by strongly guarding some hexagons, then the cops can keep the robber confined to that region while moving an extra cop to strongly guard yet another hexagon, to confine the robber even further.

Lemma 3 (Guard Expansion Lemma). Take any set H of distinct non-adjacent hexagons, no three of which are adjacent to the same hexagon. And take any game state, where some set S of cops strongly guard all the hexagons in H except some hexagon L, and there is another cop x not in S. Then the cops can move in such a way that the cops in S still always strongly guard their hexagons (after their turn) and yet eventually the cops in $S \cup \{x\}$ strongly guard all the hexagons in H.

Proof. We start by gradually moving x to a central vertex of L while maintaining the invariant that the cops in S strongly guard their hexagons (after their turn), by the Hexagon Guard Lemma. After that, if the robber is not in a proximal region of L, then the cops in $S \cup \{x\}$ strongly guard all the hexagons in H and we are done. But if the robber is in a proximal region of L, then there is a vertex v on the corresponding red path (see the diagram in Section 4.1) such that $S \cup \{x\}$ would strongly guard all the hexagons in H if x is at v. Place a guide x' at v. From then on, after each robber's turn, we perform the following steps:

1. If $S \cup \{x'\}$ does not strongly guard their hexagons (treating x' as an actual cop), move one cop/guide in $S \cup \{x'\}$ so that they (again) strongly guard their hexagons, by the Hexagon Guard Lemma. Otherwise move nothing.
2. If in step 1 we moved x' or nothing at all, then move x towards x' (if it is not already at the same vertex).

Note that this yields valid moves because on each cops' turn we move only one cop. Also, the distance from x to x' (measured after the cops' turn) never increases (since x is moved whenever x' is moved), and it decreases repeatedly until it is zero because infinitely often no cop/guide is moved in step 1, by the Hexagon Guard Lemma again. Thus eventually x is at the same vertex as x' and hence the cops in $S \cup \{x\}$ strongly guard all the hexagons in H. ◇

4.2 The Winning Strategy

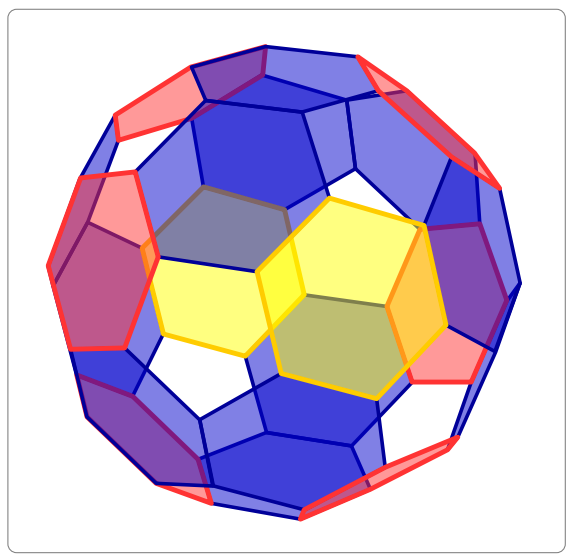

Now we are ready to present the winning strategy for 7 cops. Identify 8 of the hexagons underlying $\mathbb{G}$ whose centres form a cube, and divide them into 6 **red** and 2 **yellow** hexagons, where the yellow hexagons are opposite the centre of the cube (as in the diagram on the right). Note that no three of the 6 red hexagons are adjacent to the same hexagon.

Let S be a set of 6 of the cops. At the start, place each cop in S at a central vertex of a different red hexagon, and place the 7th cop anywhere. Once the opponent has placed the robber, let T be the set of cops in S with deviation at most 1, and note that the cops in T strongly guard their hexagons. The idea is roughly to expand strong guarding from those hexagons to all red hexagons to confine the robber to 'half of the cube', and then keep the robber there while expanding also to the yellow hexagon in that 'half' to further confine the robber to a 'square of the cube'. After that, we use the corresponding 4 cops to continue strongly guarding that 'square' while moving 2 other cops to divide the confinement region in half, and then gradually reduce it further.

We shall now go into the details of how to move the cops.

4.2.1 Movement Phase 1

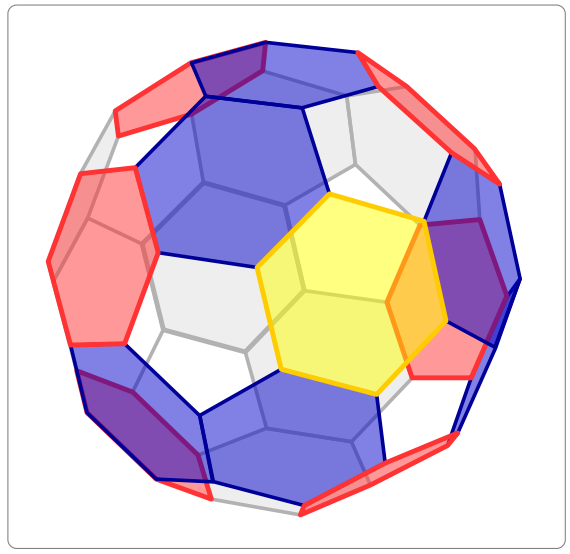

Move the cops in S to eventually strongly guard the red hexagons, by applying the Guard Expansion Lemma (Lemma 3) to expand strong guarding from the hexagons guarded by the cops in T to all the red hexagons, one hexagon at a time. After this, the robber will be confined to one of the two possible 'halves of the cube' on either 'side' of the 'ring' of red hexagons, where one 'side' is represented on the right by the coloured hexagons. (Of course, the robber is confined to only one 'side' of each red hexagon.)

Note that, during this phase, we do not care if the robber 'escapes' past any of the vertices that the cops are eventually supposed to guard. All that matters is that after finitely many moves, these 6 cops strongly guard their red hexagons and hence the robber will be confined to one 'side' of that 'ring' of hexagons.

4.2.2 Movement Phase 2

Keep the robber confined to its current 'half of the cube', while moving the remaining 7th cop to 'expand' strong guarding to the yellow hexagon in that 'half', again by the Guard Expansion Lemma (Lemma 3). After this, the robber will be confined to one of three possible 'squares of the cube', represented on the right by the coloured hexagons (the other cases are symmetric).

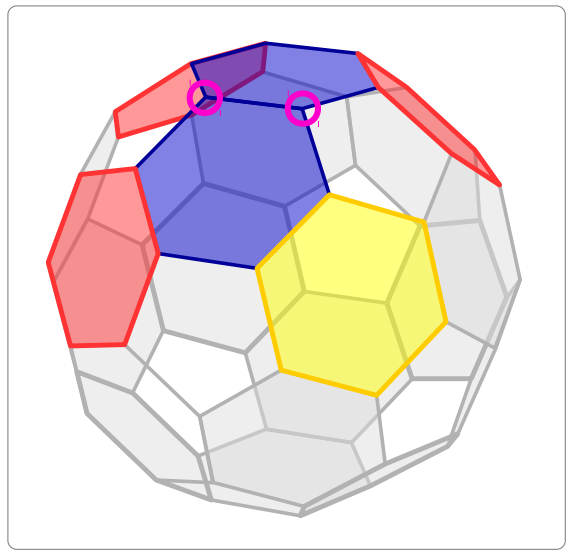

Now keep the robber confined to its current 'square', using the 4 cops that had been strongly guarding the red/yellow hexagons, while moving 2 of the other cops to the key vertices shared by blue hexagons (as indicated by the pink circles), by the Hexagon Guard Lemma (Lemma 2). After this, the robber will be confined to 'half of that square' or between the pink-circled key vertices.

4.2.3 Movement Phase 3

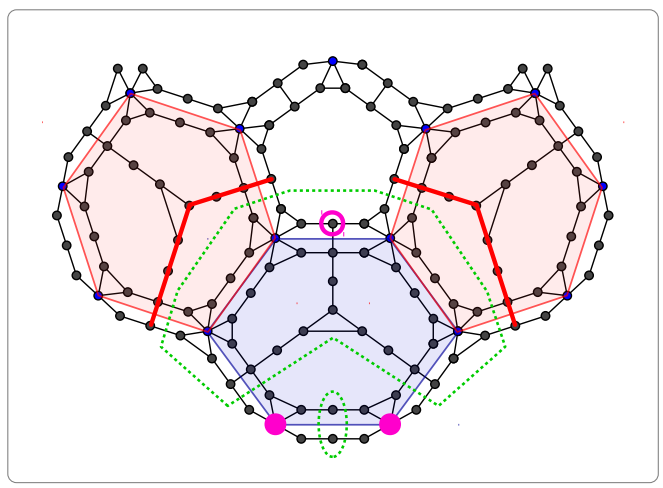

More precisely, we can assume that the robber never moves next to a cop, so the robber is now confined to one of the green-dotted regions in the diagram on the right, with 2 **red** cops strongly guarding the red hexagons (one on each red path) and 2 **pink** cops p, q shown as solid pink circles with p on the left. If the robber is in-between the pink cops, we can trivially move a third cop to catch the robber. Otherwise we maintain strong guarding of the red hexagons, while moving a 5th cop to the pink-circled vertex, by the Hexagon Guard Lemma (Lemma 2).

Maintain strong guarding of the red hexagons, until we do not have to move any red cop, by the Hexagon Guard Lemma (Lemma 2).

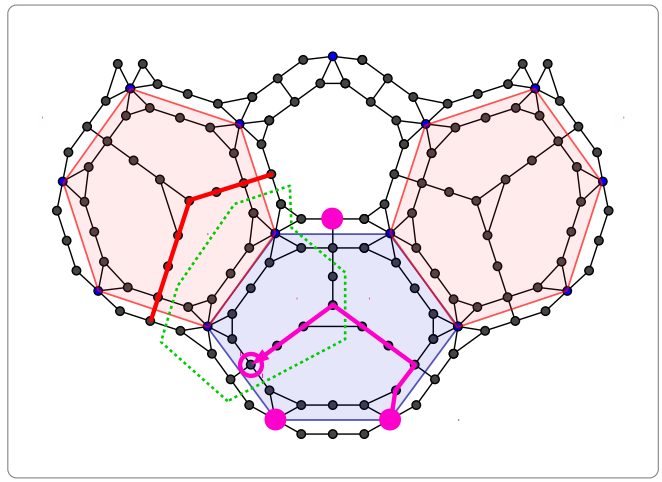

By left-right symmetry we can assume that the robber is at this point in the green-dotted region as shown on the right. Move the pink cop q one step along the pink path, and continue gradually moving it along the path while maintaining guarding of the left red hexagon. Observe that after that first step along that path, there is no need to guard the right red hexagon anymore, and that on each subsequent step, the robber is confined to a smaller region.

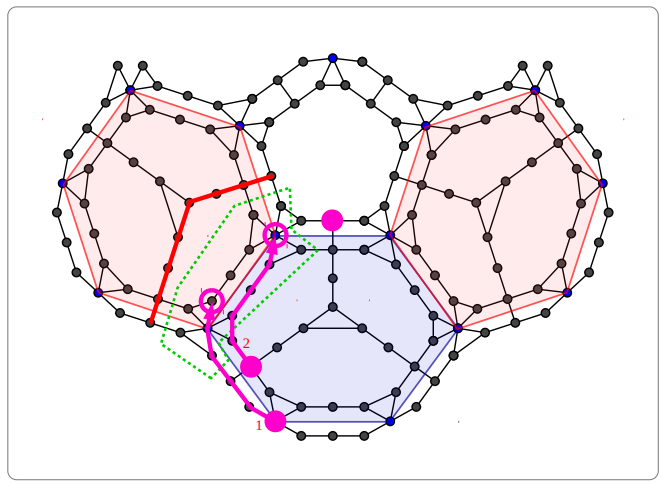

Finally, as shown on the right, gradually move the pink cop p along the given path (labelled "1"), followed by the pink cop q along the given path (labelled "2"), all the while maintaining guarding of the left red hexagon, and the robber will be caught.

5 1-Cop-Move Number 4 on a Small Graph

Although it seems difficult to find a strategy for fewer cops to win on $\mathbb{G}$, we can easily show that there is some connected (planar) subgraph $\mathbb{H}$ of $\mathbb{G}$ such that $cop_1(\mathbb{H}) = 4$. This follows readily from the following lemma.

Lemma 4 (Vertex Guard Lemma). Take any graph G and a vertex v in G. Then $cop_1(G) \leq cop_1(G-v)+1$.

Proof. Let $c = cop_1(G-v)$. Then we can use 1 cop to guard v by staying there without moving, forcing the robber to never move to v, and hence we can use c other cops to catch the robber on the graph $G-v$. ◇

Theorem 5. There is a connected planar graph G with at most 720 vertices such that $cop_1(G) = 4$.

Proof. Let $G_0 = \mathbb{G}$ and let n be the number of vertices in G_0. For each $k \in [1..n-1]$ let $G_k = G_{k-1} - v_k$ where v_k is a vertex in G_{k-1} that is not a cut vertex (i.e. G_k is still connected). Clearly $cop_1(G_{n-1}) = 1 \leq 4$, so there is some minimum $m \in [0..n-1]$ such that $cop_1(G_m) \leq 4$, If $m = 0$, then $cop_1(G_m) = cop_1(\mathbb{G}) \geq 4$. Otherwise if $m > 0$, then $cop_1(G_{m-1}) > 4$ and hence $cop_1(G_m) \geq 4$ by the Vertex Guard Lemma. In either case, $cop_1(G_m) = 4$ and G_m is a connected (planar) subgraph of $\mathbb{G}$. ◇

6 Open Questions

It is not clear what the true value of $cop_1(\mathbb{G})$ is, and it would be very interesting if it was more than 4, because then the robber's winning strategy against 4 cops would have to be very different from the one given in this paper against 3 cops. One also hopes that we will eventually find an explicit simpler and smaller finite connected planar graph with 1-cop-move number exactly 4, and get a better understanding of whether finite connected planar graphs have bounded 1-cop-move number or not.

References

[1] Martin Aigner and M Fromme. A game of cops and robbers. *Discrete Applied Mathematics*, 8:1–12, 1984.

[2] Deepak Bal, Anthony Bonato, William B Kinnersley, and Paweł Prałat. Lazy cops and robbers played on random graphs and graphs on surfaces. *Journal of Combinatorics*, 7(4):627–642.

[3] Deepak Bal, Anthony Bonato, William B Kinnersley, and Paweł Prałat. Lazy cops and robbers on hypercubes. *Combinatorics, Probability and Computing*, 24(6):829–837, 2015.

[4] Anthony Bonato. Conjectures on cops and robbers. In *Graph Theory*, pages 31–42. Springer, 2016.

[5] Anthony Bonato and Richard J. Nowakowski. *The game of cops and robbers on graphs*. American Mathematical Society, 2011.

[6] Nancy E Clarke and Gary MacGillivray. Characterizations of k-copwin graphs. *Discrete Mathematics*, 312:1421–1425, 2012.

[7] Alan Frieze, Michael Krivelevich, and Po-Shen Loh. Variations on cops and robbers. *Journal of Graph Theory*, 69(4):383–402, 2012.

[8] Ziyuan Gao and Boting Yang. The cop number of the one-cop-moves game on planar graphs. In *International Conference on Combinatorial Optimization and Applications*, pages 199–213. Springer, 2017.

[9] Richard Nowakowski and Peter Winkler. Vertex-to-vertex pursuit in a graph. *Discrete Mathematics*, 43(2-3):235–239, 1983.

[10] David Offner and Kerry Ojakian. Variations of cops and robber on the hypercube. *Australasian J. Combinatorics*, 59:229–250, 2014.

[11] Brendan W Sullivan, Nikolas Townsend, and Mikayla Werzanski. The 3x3 rooks graph is the unique smallest graph with lazy cop number 3. *arXiv preprint arXiv:1606.08485*, 2016.

[12] Boting Yang and William Hamilton. The optimal capture time of the one-cop-moves game. *Theoretical Computer Science*, 588:96–113, 2015.